First in Class First in Life

Cosmo School

Date: 19/08/2020

2nd Term, 2020

Revision worksheet (W/S-1)

Subject: **G. Science** Chapter: **Types and parts of plant**

1. Re-arrange the jumbled letters and make meaningful words with the help from the picture:

a. 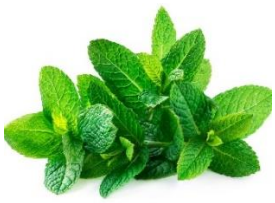 afle _____

b. 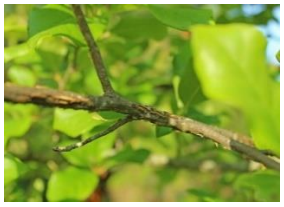 nrbach _____

c. 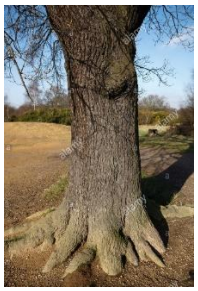 nrkut _____

2.

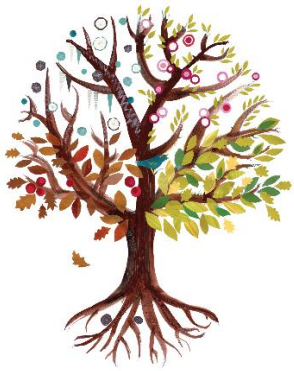

Fill in the blanks with the following appropriate word:

shrubs	climber	herbs	herbs

a. _____ are small but strong plants.

b. _____ have soft stems.

c. _____ are weak plants.

d. Grapevine is a _____.

3.

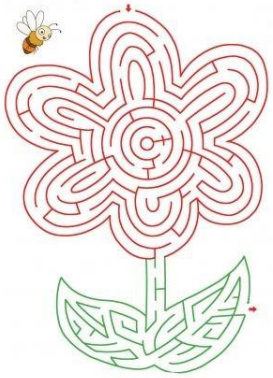

Read the following sentences and put a tick (√) mark on the correct option:

a. Jackfruit plant is not a shrub. **(True / False)**

b. Some plants have thorns. **(True / False)**

c. Plants are made up of only stem, roots and leaves. **(True / False)**

d. Jasmine is a climber. **(True / False)**

4. Find out the names of the following from the given options:

rose	apple tree	money plant	pumpkin plant

a) A shrub that has flowers

b) A fruit tree

c) A climber

d) A creeper

5. Identify the herbs and put a tick (√) on the picture which are given below:

a) China rose	b) Coriander	c) Money plant

6. Identify the shrub and put a tick (√) on the picture which are given below:

a) Sunflower	b) Grass	c) Mango tree

7. Identify the creeper and put a tick (√) on the picture which are given below:

a) Money plant	b) Chili	c) Pumpkin

8. Identify the climber and put a tick (√) on the picture which are given below:

a) Coriander	b) Money plant	c) Banana

Prepared by: Quamrun Nahar Rakhi, **e-mail**: qnrakhi@gmail.com